Comparing Fractions

Shade correctly and write <, > or = to compare the fractions.

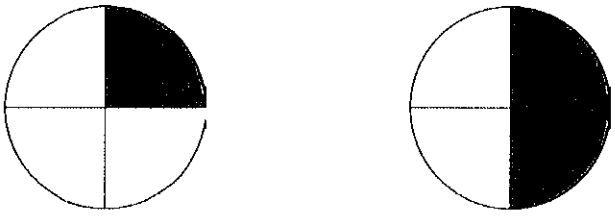

$\frac{1}{4}$ < $\frac{2}{4}$

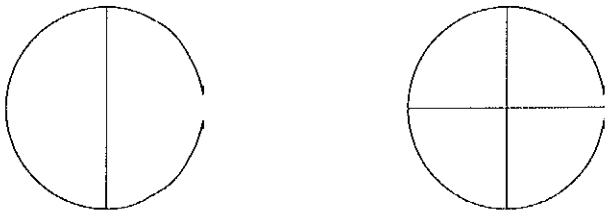

$\frac{1}{2}$ ☐ $\frac{3}{4}$

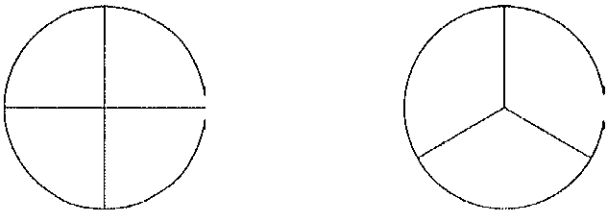

$\frac{3}{4}$ ☐ $\frac{2}{3}$

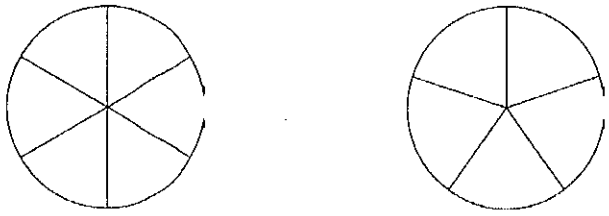

$\frac{4}{6}$ ☐ $\frac{1}{5}$

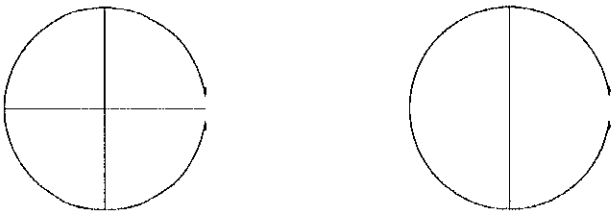

$\frac{4}{4}$ ☐ $\frac{1}{2}$

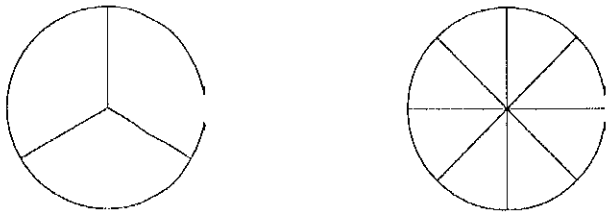

$\frac{1}{3}$ ☐ $\frac{3}{8}$