Numbers to 10

Chapter 1

Name: _____ Class: _____ Date: _____

Worksheet 1

Counting to 10

Count and write the missing numbers.

1 (a)

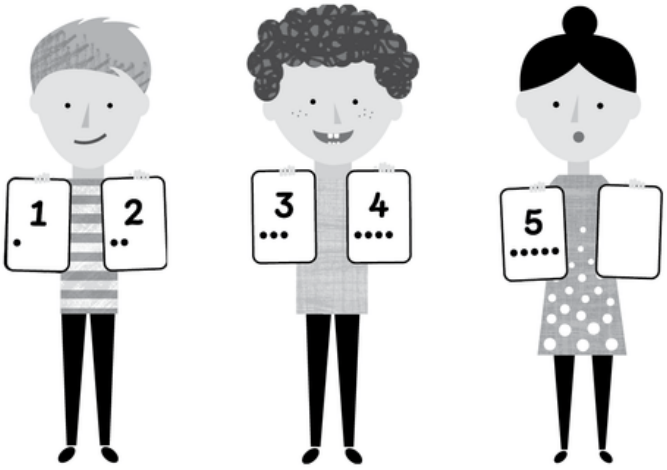

(b)

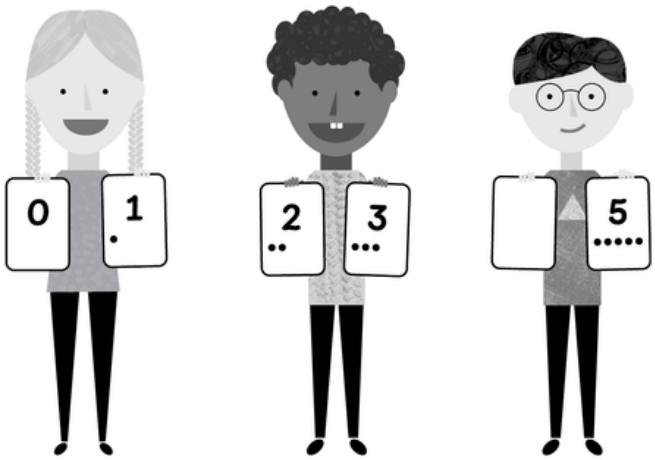

Copyright © 2014 Maths — No Problem! and produced in collaboration with Shing Lee Publishers Pte Ltd.

2 (a)

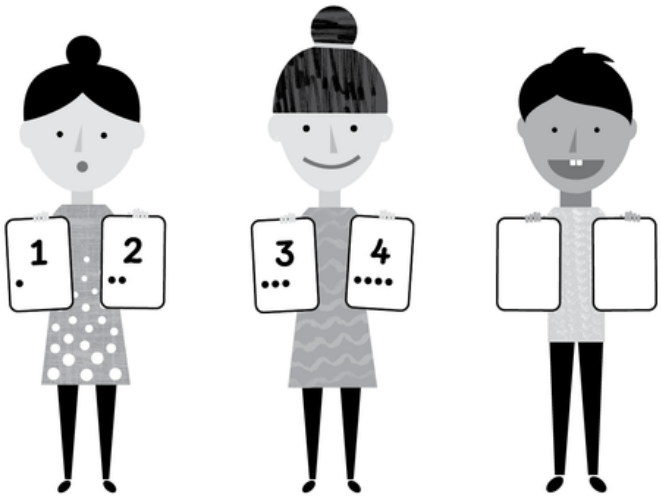

(b)

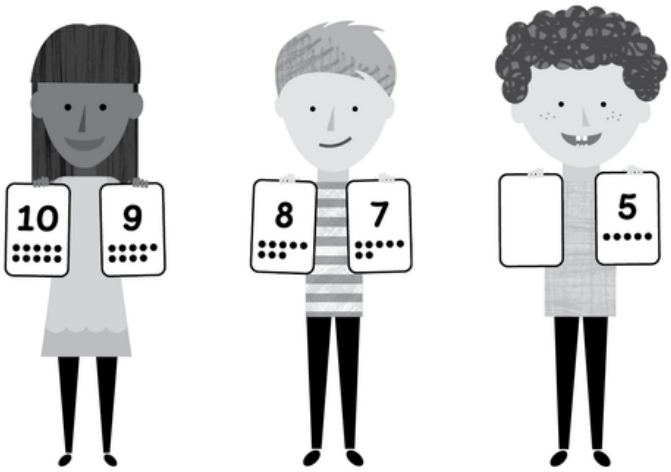

3 (a)

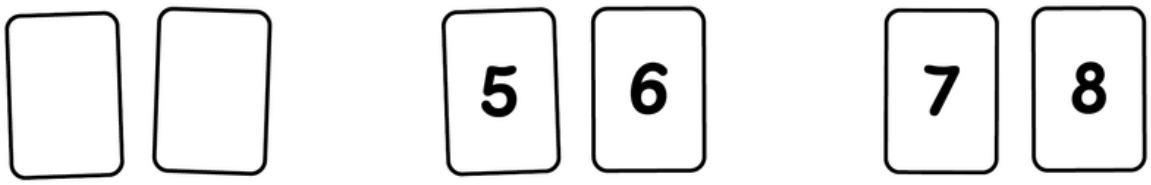

(b)

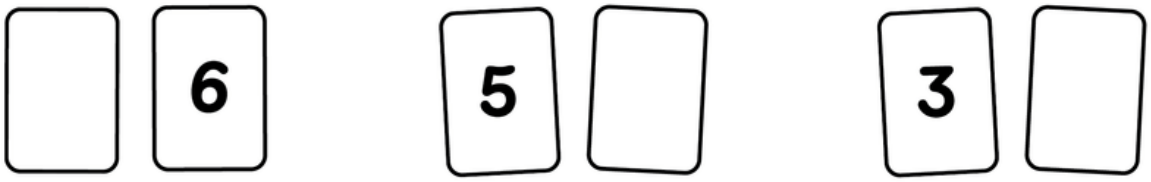

Copyright © 2014 Maths — No Problem! and produced in collaboration with Shing Lee Publishers Pte Ltd.